Name: _____ Math Practice: Page 22

Class: _____ Date: _____

Find the number of lines of symmetry for each object below. Draw the lines of symmetry on each figure.

1) 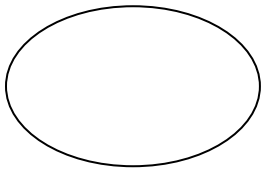 _____	2) 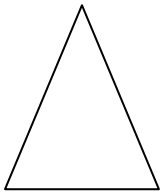 _____	3) 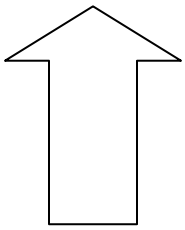 _____
4) 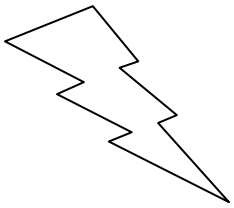 _____	5) 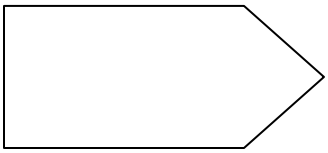 _____	6) 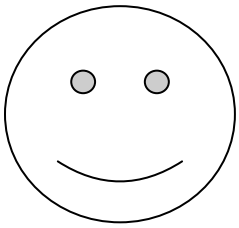 _____

Use the perpendicular bisector method to reflect the figures over the given lines.

7) 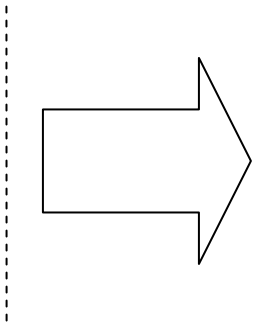	8) 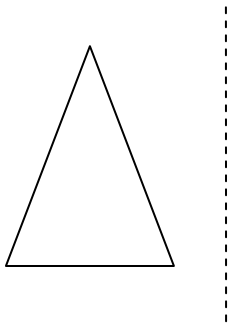
9) 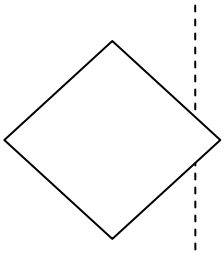	10) 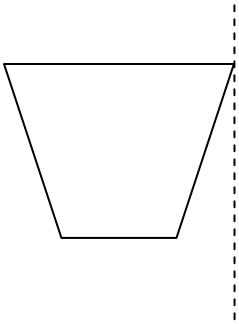