Name: _____ Math Practice: Page 23

Class: _____ Date: _____

Directions: Identify the transformation that is demonstrated below. Write the word <u>translation</u>, <u>reflection</u>, <u>scaling</u>, or <u>rotation</u> on the line provided.

1. 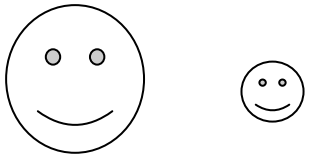

_____

2. 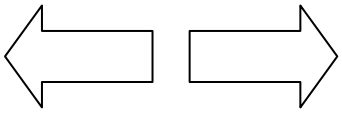

_____

3. 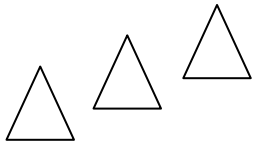

_____

4. 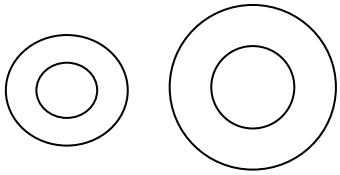

_____

5. 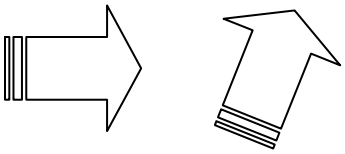

_____

6. 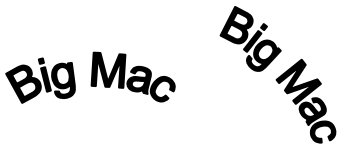

_____

7. Which figure below shows a reflection?

A. 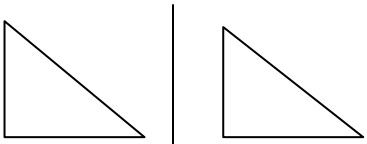

B. 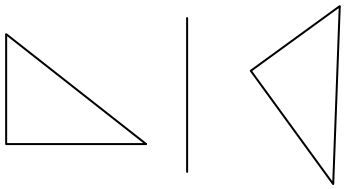

C. 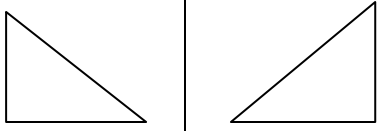

D. 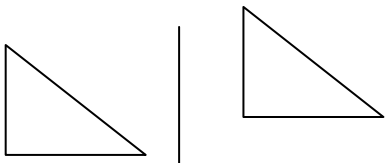

Does each figure have <u>rotational symmetry</u>? If yes, write the <u>angle of rotation</u>. If no, write <u>none</u>.

8. 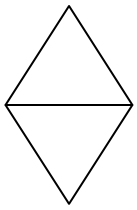

_____

9. 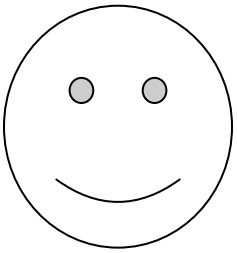

_____

10. 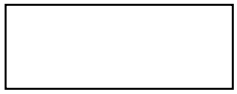

_____